Clock Learning
Free Printable

Thanks for downloading from abcdeelearning.com! I hope you enjoy this FREE download. By downloading this product, you are licensed as a single user for classroom and personal use. Do not copy or claim as your own, any part of these materials. You may share this through social media, but please provide credit to my site through a clickable link.

Thank you to the amazing clip art artists that helped me be able to create these worksheets!

Thank you
Happy learning!

Tell the Time

Directions: Read the time on the clock and write it below on the line.

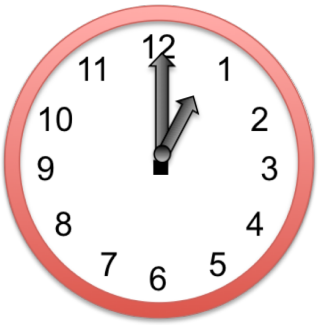

_____

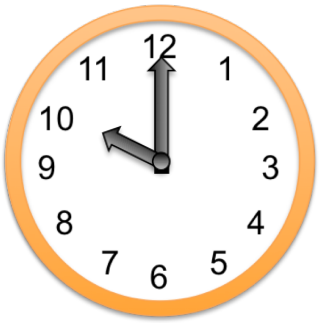

_____

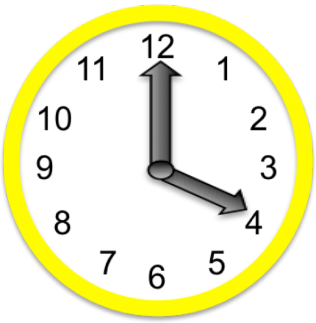

_____

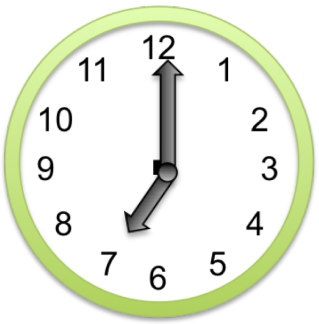

_____

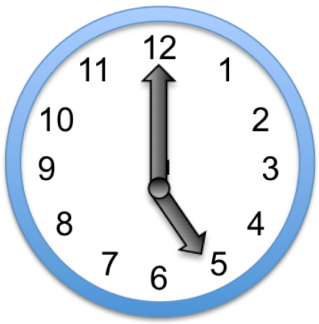

_____

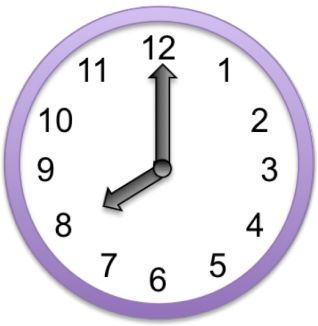

_____

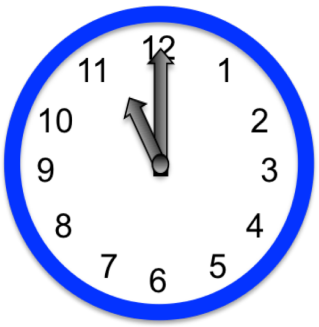

_____

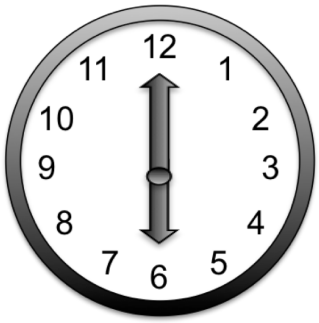

_____

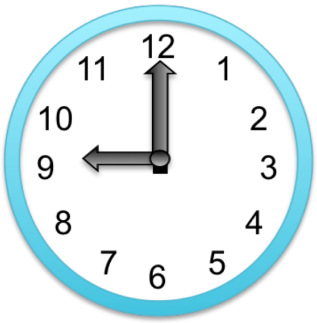

_____

Tell the Time

Directions: Read the time on the clock and write it below on the line.

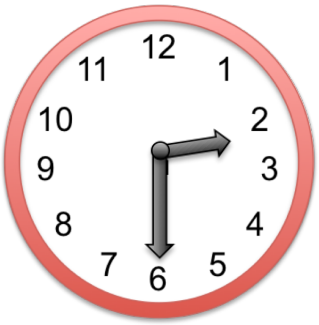

_____

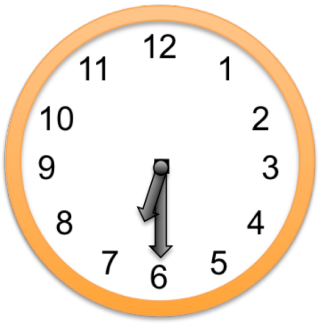

_____

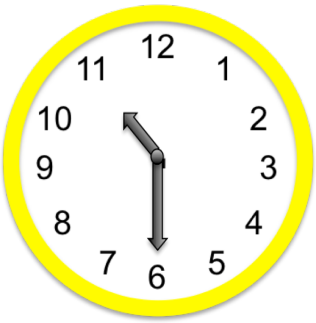

_____

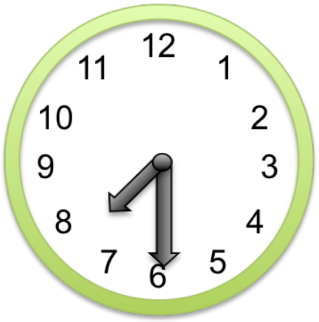

_____

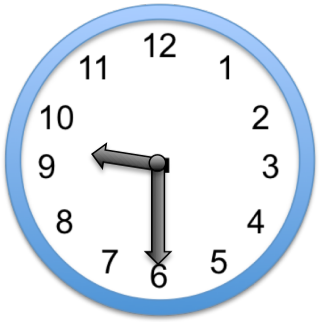

_____

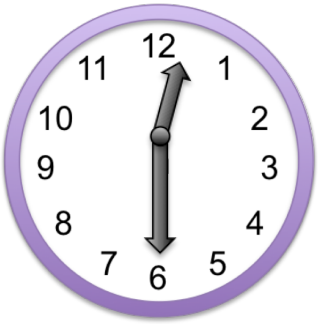

_____

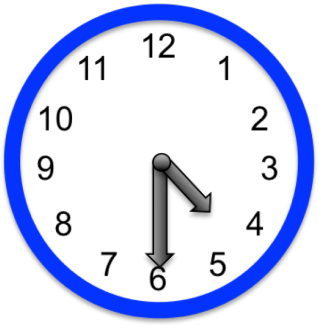

_____

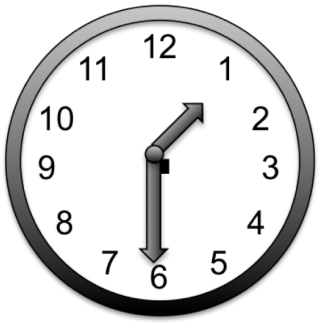

_____

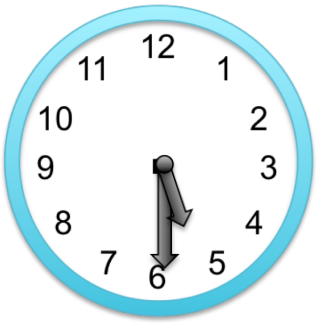

_____

Tell the Time

Directions: Read the time on the clock and write it below on the line.

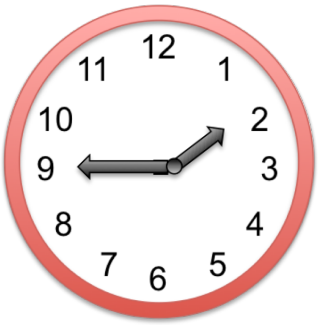

_____

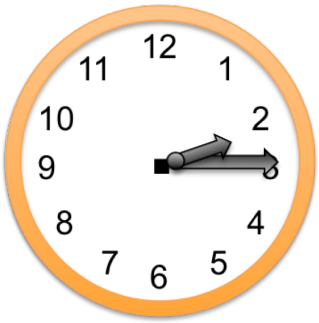

_____

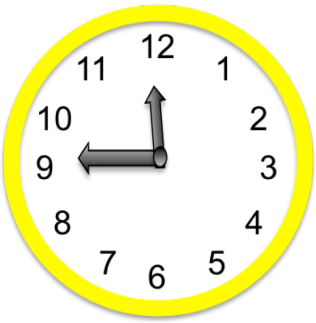

_____

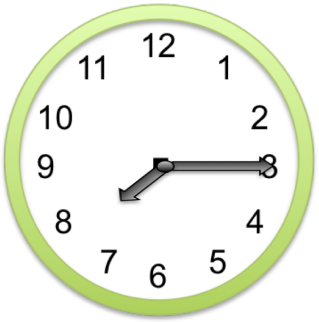

_____

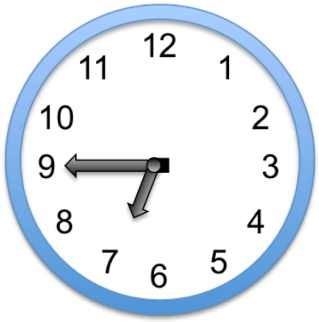

_____

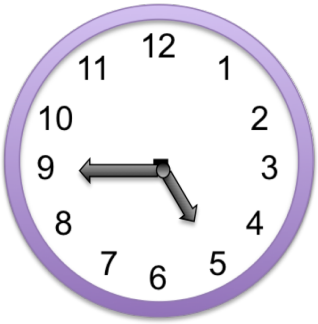

_____

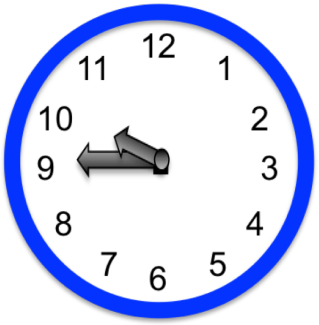

_____

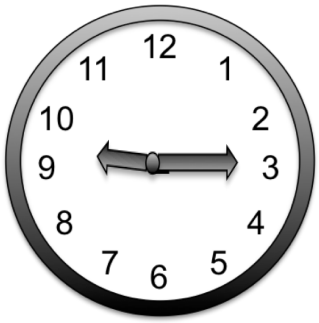

_____

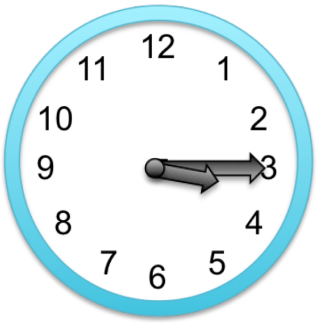

_____

Match the Clocks

Directions: Draw a line to match the digital clocks to the analog clocks that are the same time.

1:00

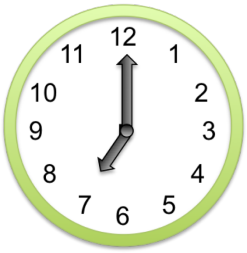

6:00

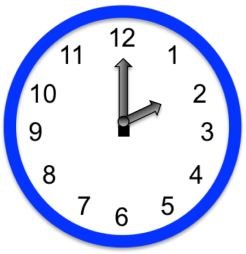

2:00

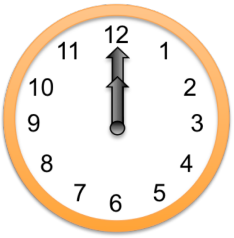

7:00

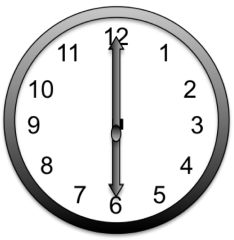

12:00

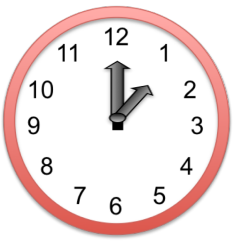

Abcdeelearning.com

Match the Clocks

Directions: Draw a line to match the digital clocks to the analog clocks that are the same time.

11:30

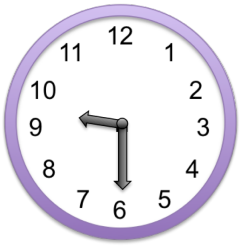

3:30

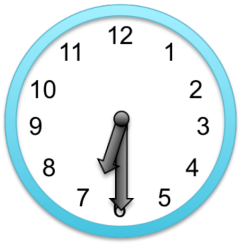

6:30

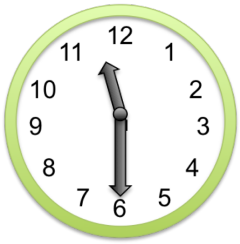

5:30

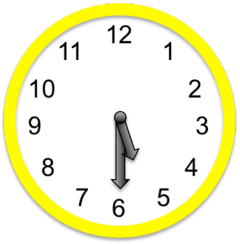

9:30

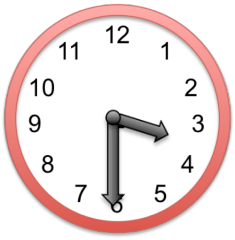

Abcdeelearning.com

Match the Clocks

Directions: Draw a line to match the digital clocks to the analog clocks that are the same time.

8:15

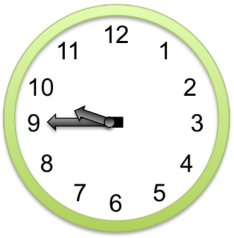

5:15

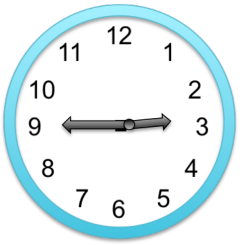

9:45

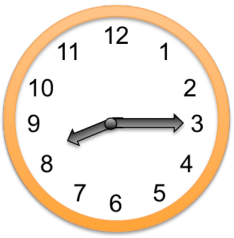

1:45

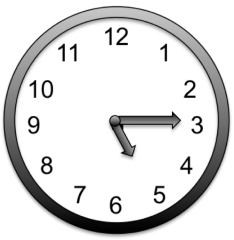

3:45

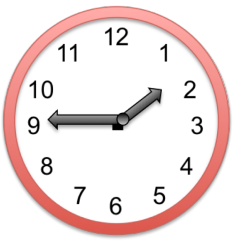

Abcdeelearning.com

What time is it?

Directions: Look at the digital clock below each analog clock and draw in the arrows to match the that time.

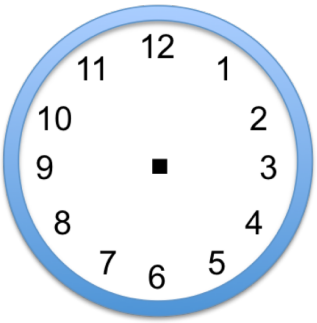

3:00

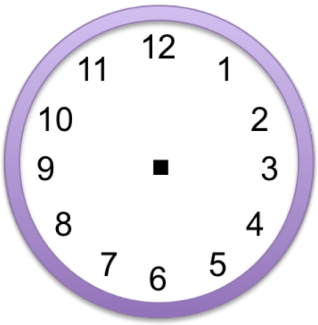

5:00

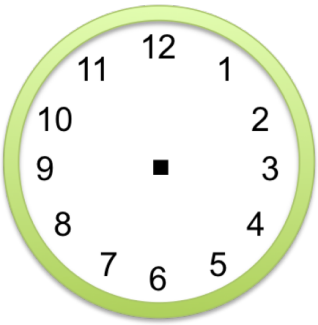

12:00

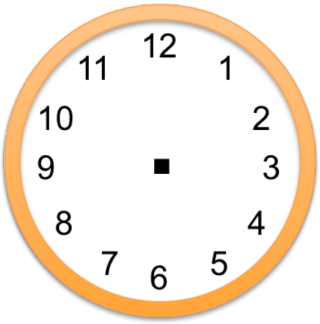

6:00

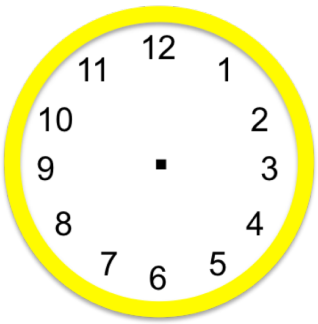

8:00

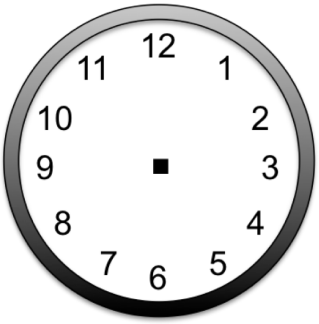

2:00

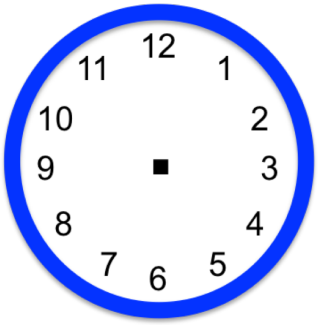

10:00

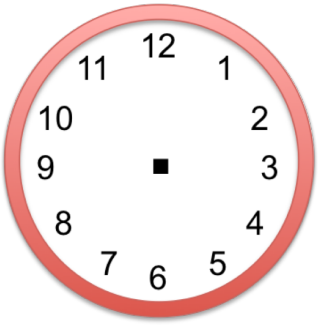

4:00

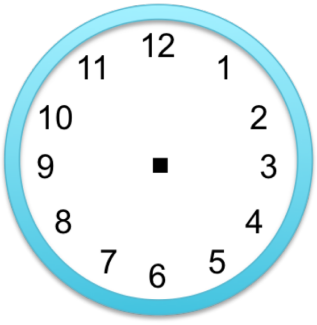

7:00

Abcdeelearning.com

What time is it?

Directions: Look at the digital clock below each analog clock and draw in the arrows to match the that time.

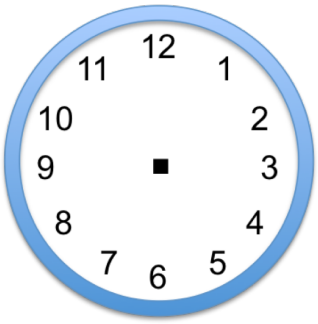

12:30

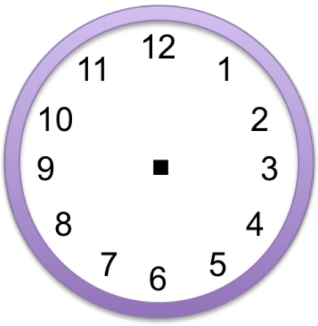

2:30

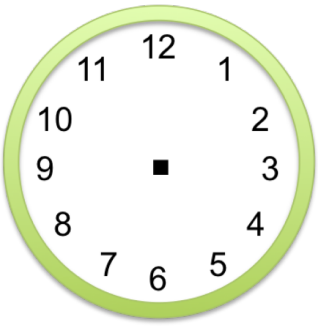

7:30

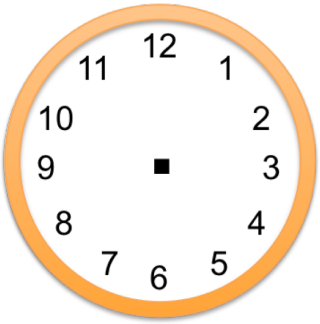

1:30

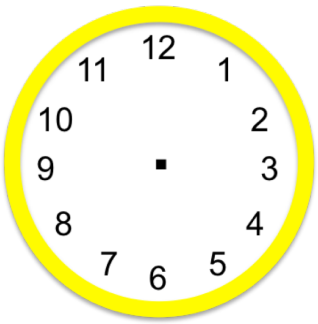

5:30

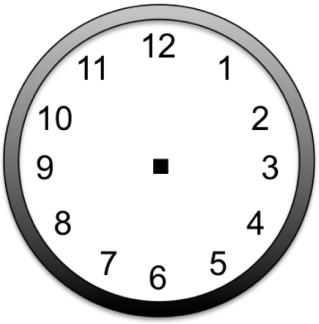

11:30

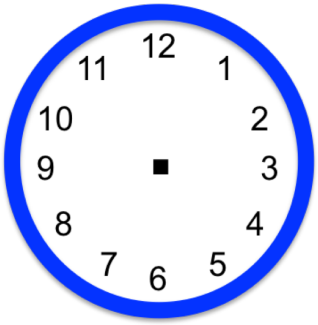

6:30

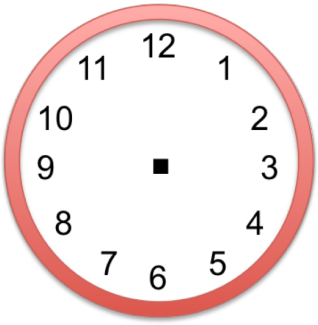

10:30

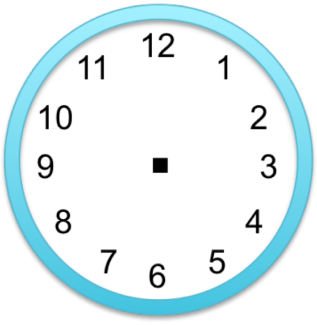

4:30

Abcdeelearning.com

What time is it?

Directions: Look at the digital clock below each analog clock and draw in the arrows to match the that time.

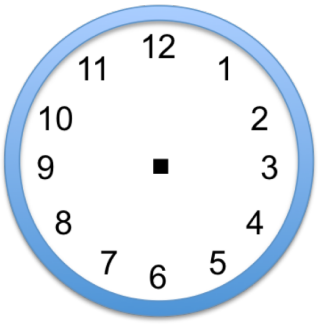

2:45

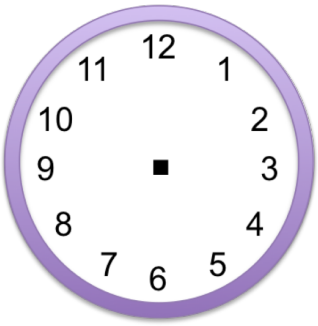

10:15

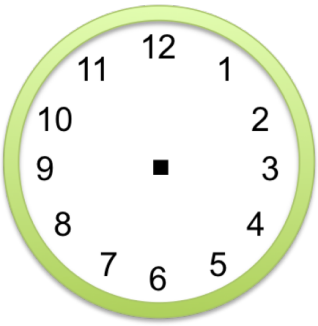

9:45

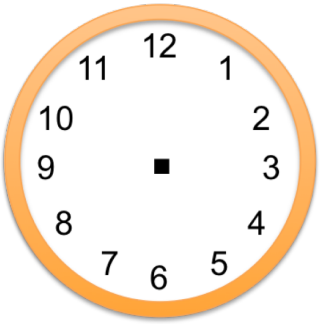

4:15

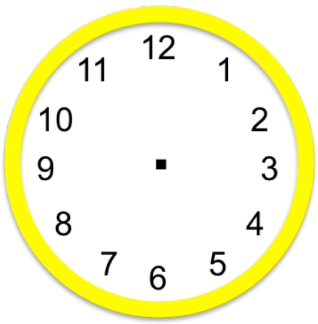

7:45

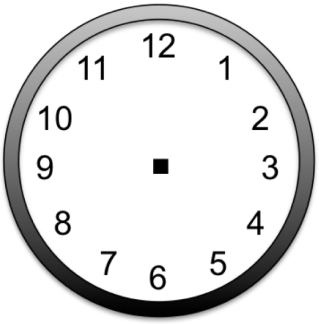

12:45

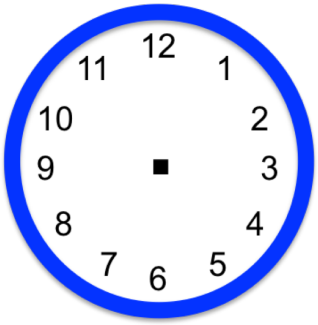

4:45

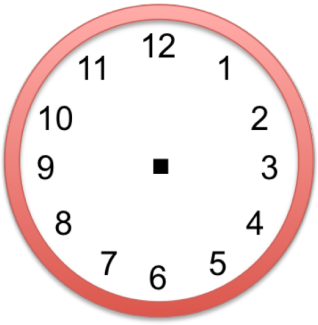

3:15

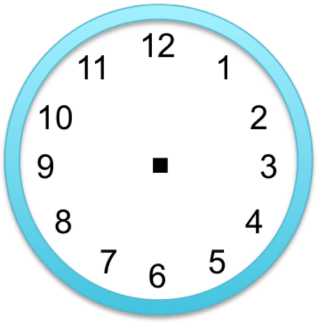

7:15